Social Studies

Science

Ag-venture With Pumpkins

Use the IAITC Pumpkin Ag Mag to help you work through this worksheet!

Some Native American nations developed a way to grow pumpkins call the “Three Sisters.” In your own words, explain the benefits of this growing technique.

Use the data given in the Ag Mag to create a bar graph!

Y-Axis: _____

X-Axis: _____

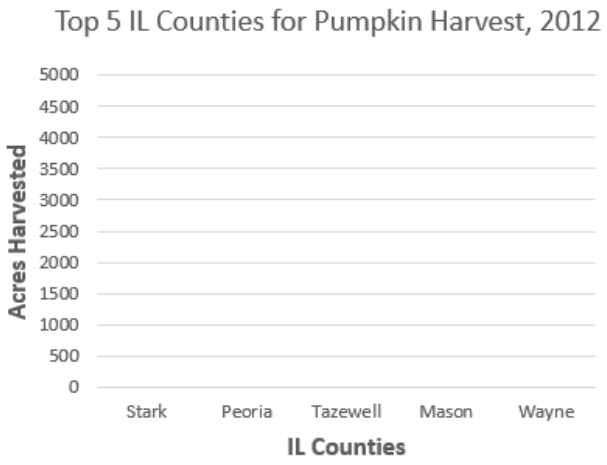

Draw and label the 4 stages in the pumpkin life cycle!

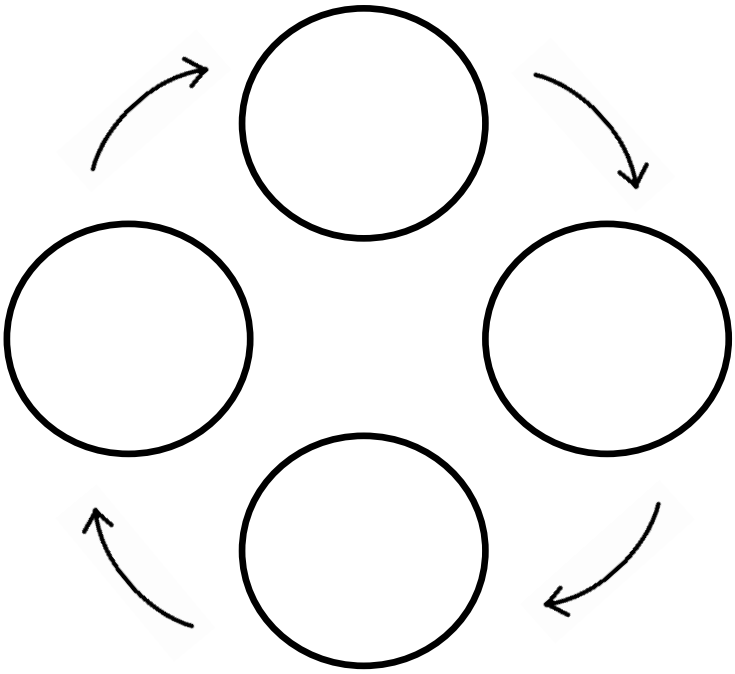

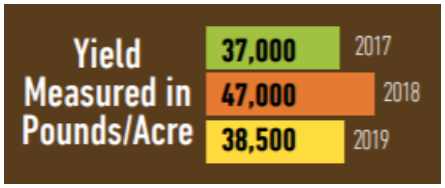

Using the data below, calculate the differences of yield between each year. Make sure to include the measurement in your answer!

2017-2018: _____

2018-2019: _____

TEACHER RESOURCES

Answer Key

The Native Americans developed a way to grow pumpkins call the “Three Sisters.” In your own words, explain the benefits of this growing technique.

Answers should focus on how Native Americans grew corn, beans, and pumpkins together because each crop helps the other crop grow. The beans leave nutrients in the soil that are beneficial to corn growth. The pumpkins cover the ground and protect the soil, keeping it moist and decreased weed growth. The corn has sturdy stalks that helped the bean plants grow.

Use the data given in the Ag Mag to create a bar graph!

Y-Axis: *Acres Harvested*

X-Axis: *IL Counties*

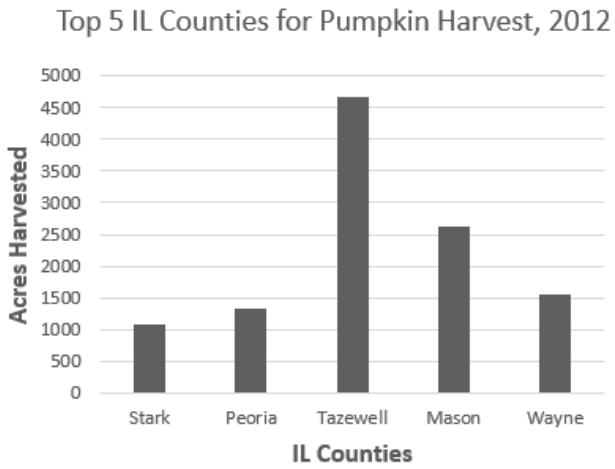

Draw and label the 4 stages in the pumpkin life cycle!

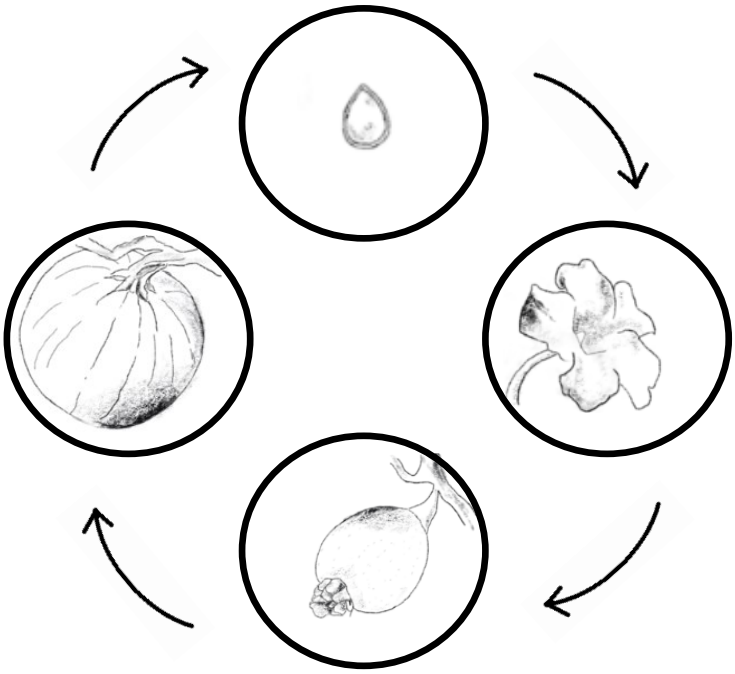

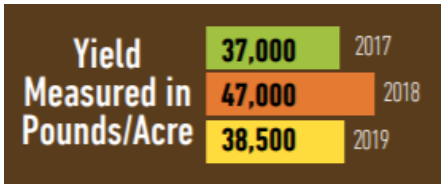

Using the data below, calculate the differences of yield between each year. Make sure to include the measurement in your answer!

47,000 - 37,000 = 10,000

47,000 - 38,500 = 8,500

2017-2018: *10,000 pounds/acre*

2018-2019: *8,500 pounds/acre*